6 The Junk Seller

0425CH06

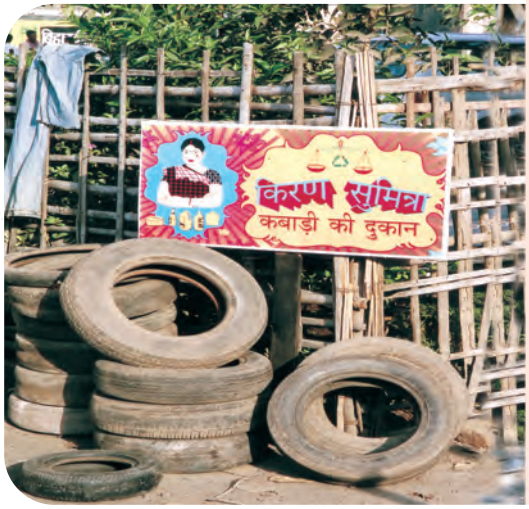

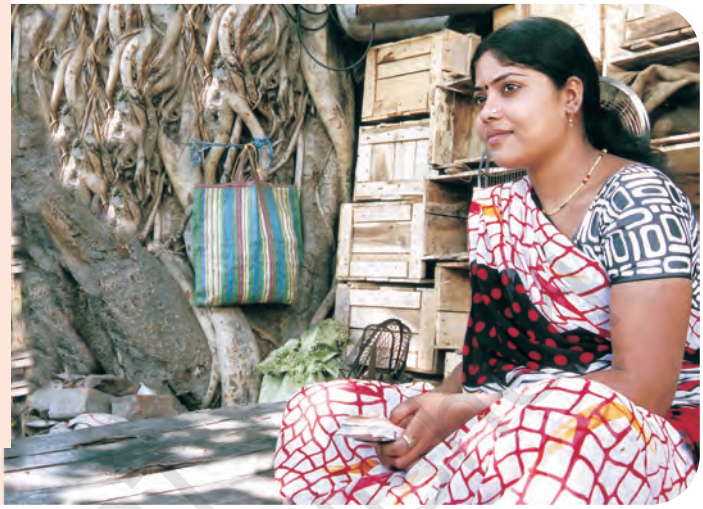

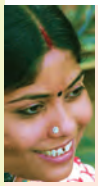

Have you ever met a *Kabariwali* – a woman who sells junk? This is a true story told by Kiran, who has a junk shop in Patna.

I studied in a Hindi medium school in my village. My father wanted girls to study like boys. I loved Hindi and Science, but I hated Maths! Today Maths is most useful for my work. I could never imagine this in school.

What about you? Do you also find Maths difficult?

What is the most difficult thing in your Maths book?_____

What do you think is the easiest lesson? _____

When I was young, my father died in an accident. So my mother worked as a servant in some houses. We had a difficult time. I had to leave school after Class VIII. I wanted to study more but my mother got me married.

My husband's family lived in a mud house. His two brothers and his sister did not go to school. He had a tea stall.

© NCERT not to be republished

Find out: how much for a cup of tea?

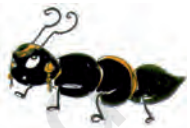

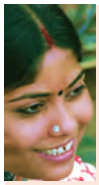

Ask people and find out the cost of a cup of tea

★ at a tea stall _____

★ at a hotel _____

If a person who runs a tea stall earns Rs 30 in a day, how much will he earn in 10 days? _____

And in a month? _____

How did you get the answer? Discuss.

I thought of starting my own business. I thought I should open a bangle shop or a tailor shop. But my uncle said that we could earn a lot by opening a junk shop.

In 2001, my mother-in-law and I opened a junk shop. We took a loan of Rs 8000 for the shop.

Find out: what is a loan?

★ Have you ever heard of someone taking a **loan**? For what? _____

★ How much loan was taken? _____

★ How much money was paid back? _____

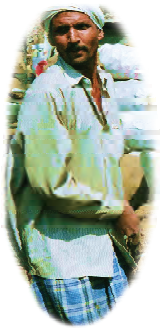

Hariya and Babu want to buy a handcart for Rs 300.

Hariya

I have taken a loan of Rs 300 from a bank for six months. I will pay Rs 51 every month to the bank.

But I have taken a loan of Rs 300 from Chunnilal. After six months, I will pay back Rs 360.

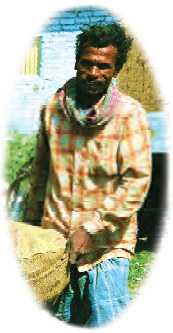

Babu

Who has to pay back more — Hariya or Babu? _____

© NCERT not to be republished

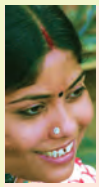

People laughed and teased us about our work. They called it *ganda kaam* or 'dirty business'. But I did not think so. I knew this idea would work.

Now we have a *pucca* house with electricity. We have a fridge, a TV and a gas stove. My husband's brothers, sister and also my daughter go to school.

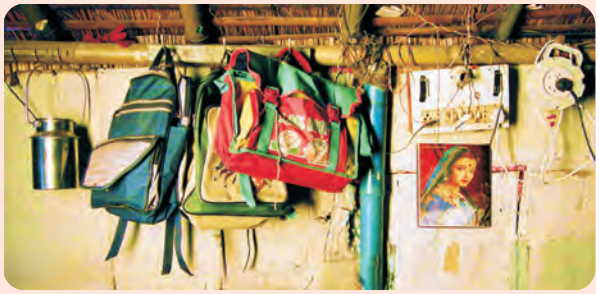

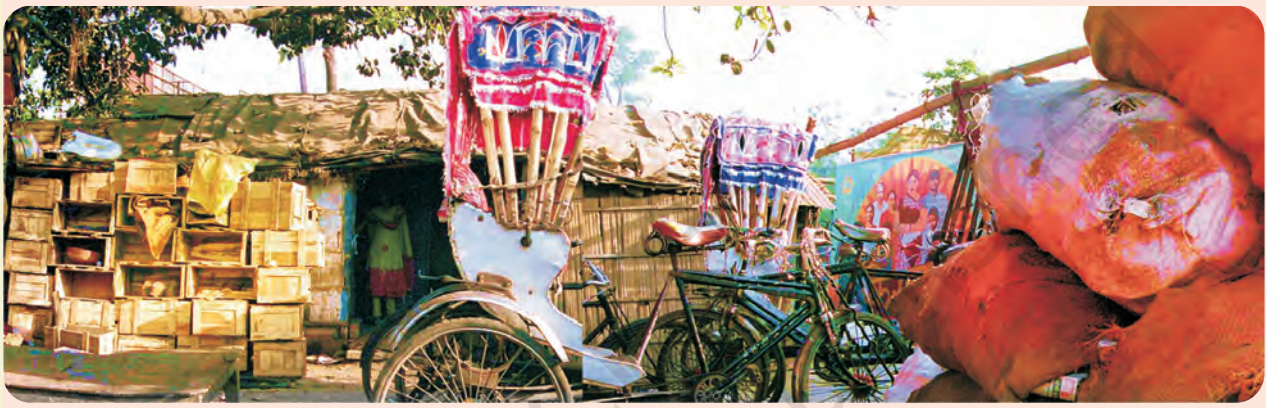

I have 9 rickshaws of my own. I give the rickshaws on rent, each for Rs 20 a day. On Sundays I do not take any money for them.

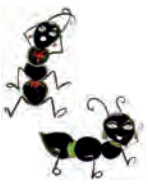

How Much does Kiran Earn from 9 Rickshaws in a Day?

For 1 rickshaw she gets Rs 20 per day.

So, for 9 rickshaws she will earn Rs _____.

How did you do it?

Hey! I will do it like this — 9 times 2 is 18. So, 9 times 20 is 180.

But I find this easier. For 10 rickshaws she will get Rs 20 × 10 = Rs 200. So, for 9 rickshaws, she will get Rs 200 – ___ =___ .

Think of some other ways to do it.

Encourage children to use their own strategies to solve such problems. There should be discussion on how they arrived at their answers.

* In a week how much does Kiran earn from one rickshaw?

* ***Do it mentally and write the answers.***

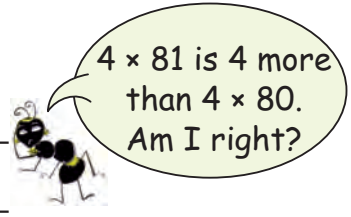

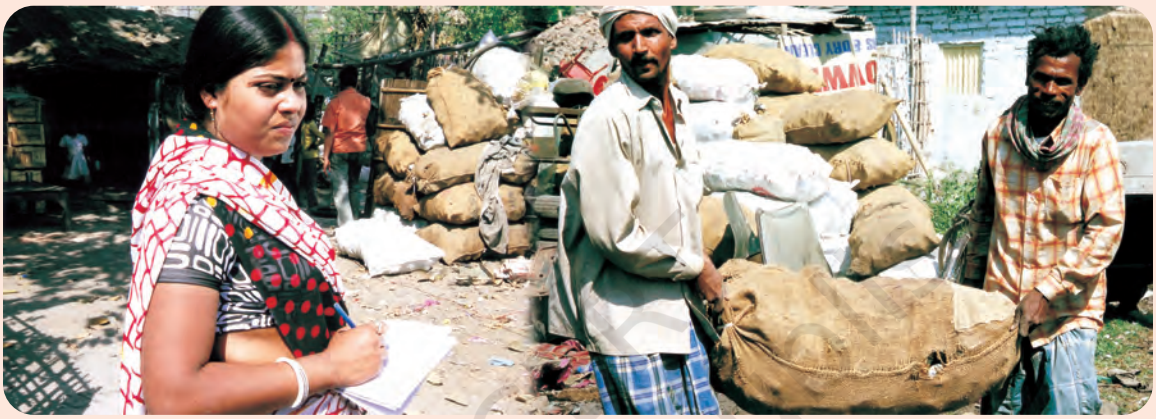

2×6 = _____	4×80 = _____
20×6 = _____	4×81 = _____
2×60 = _____	9×25 = _____
3×42 = _____	31×9 = _____

I have my own small junk shop. I buy junk from junk collectors. They go from house to house and bring junk on handcarts. I then sell it at the big shop.

How Much to Pay for this Junk?

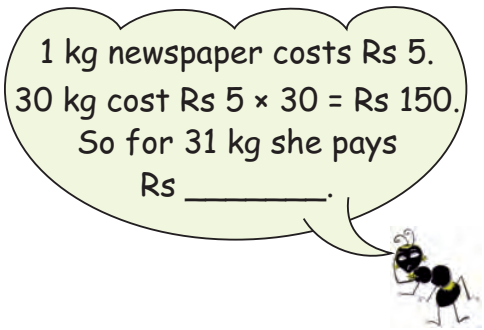

Kiran has bought some junk from junk collectors.

Look at the next page the rate list to see today's rates. Help Kiran to find out the cost of the junk.

* How much will Kiran pay for 31 kg newspaper?

This exercise encourages children to use different strategies (other than the standard algorithm) for doing multiplication.

Rate-List

Kind of Junk	Price of 1 Kg
1. Waste Paper	Rs 4/-
2. Newspaper	Rs 5/-
3. Iron	Rs 12/-
4. Brass	Rs 170/-
5. Plastic	Rs 10/-

* How much will Kiran pay for 42 kg newspaper?
* Also find the cost of:
  a) 22 kg of plastic
  b) 23 kg of waste paper
  c) 12 kg of iron

Can you do this without writing?

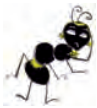

Guess the total money Kiran will pay to the junk collectors. Will it be
— More than 600?
— Less than 600?

Smart Kiran Sells the Junk

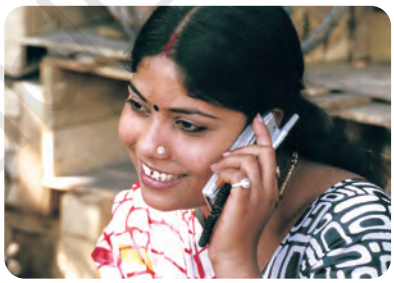

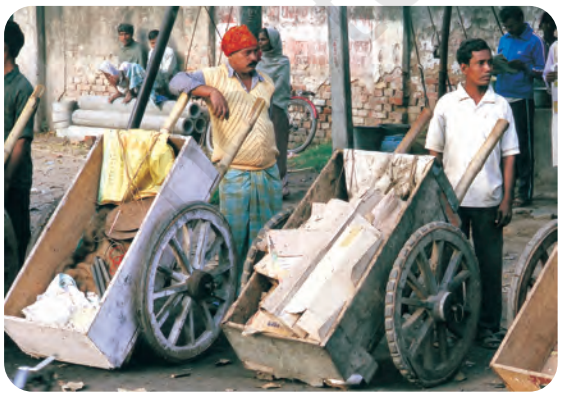

Kiran sells her junk to a big shop. She checks the prices on her mobile phone and sells only when she gets a good price.

Today she has gone to sell plastic, newspaper, iron and brass at Dinu's big shop.

Dinu weighs 32 kg iron, 4 kg brass, 152 kg newspaper, 63 kg plastic.

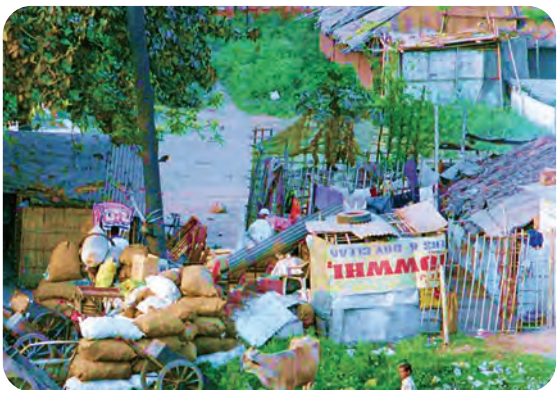

© NCERT not to be republished

A. How much will Dinu pay for 63 kg plastic?

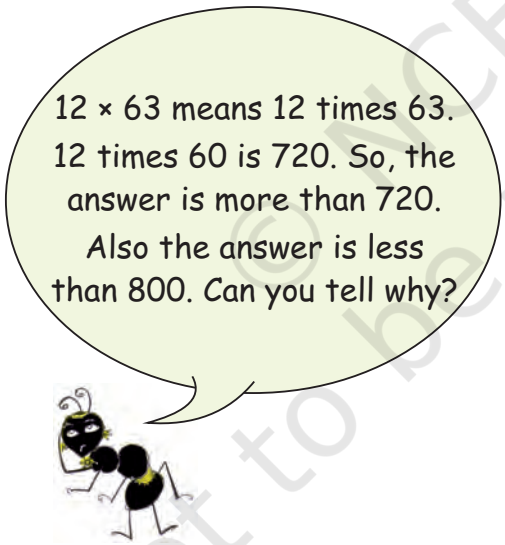

The rate of 1 kg plastic is Rs 12. So the cost of 63 kg plastic will be Rs 12 × 63.

Remember, you used boxes to multiply two numbers in Class III.

Dinu's Rate-List

Kind of Junk	Price of 1 Kg
1. Newspaper	Rs 6/-
2. Iron	Rs 14/-
3. Brass	Rs 180/-
4. Plastic	Rs 12/-
5. Waste Paper	Rs 4.50/-

	60	3
10	60 × 10 **600**	3 × 10 **30**
2	60 × 2 **120**	3 × 2 **6**

Dinu added the numbers in the boxes:

```
  600
  120
   30
+   6
 ----
  756
```

So, for 63 kg plastic, Dinu will give Rs 756.

* Kiran bought 1 kg plastic for Rs 10, but sold 1 kg plastic for Rs 12. How much money does she earn on selling 1 kg plastic? Rs _____

So, how much money does she earn for 63 kg? Rs _____

© NCERT not to be republished

B. *Kiran sells 32 kg iron*

* How much money will Dinu pay for 32 kg iron?
* Kiran buys 1 kg iron for Rs 12, but sells it for Rs 14.

How much does she earn when she sells 32 kg iron? Rs _____

C. *What will Dinu pay for 152 kg newspaper?*

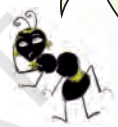

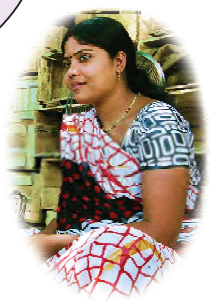

The rate of 1 kg newspaper is Rs 6. So the cost of 152 kg newspaper is Rs 6 × 152.

Dinu writes:

	100	50	2
6	100 × 6 **600**	50 × 6 **300**	2×6 **12**

6 × 100 = 600. So, the answer is more than 600. Is the answer less than 1000? How did you guess?

Then he adds the numbers in the boxes:

```
   600
   300
+   12
  ----
   912
```

I bought 1 kg newspaper for Rs 5, but sold it for Rs 6. How much money did I earn by selling 152 kg of newspaper? _____

So, for 152 kg newspaper he will give Kiran Rs 912.

D. *What does Dinu pay for brass?*

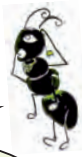

How much money will Dinu pay for 4 kg brass? _____

Guess the answer first.

© NCERT not to be republished

First guess the answer and then calculate:

a) $37 \times 18 =$

b) $45 \times 24 =$

c) $69 \times 52 =$

d) $77 \times 55 =$

e) $142 \times 5 =$

f) $382 \times 3 =$

g) $2 \times 175 =$

h) $4 \times 206 =$

Fill My Diary

Kiran bought some junk from the junk collectors. She paid them Rs 841. She sold the junk at Dinu's big shop and Dinu gave her these notes and coins.

6 notes of 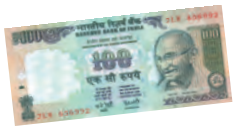

3 notes of 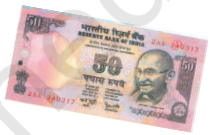

8 notes of 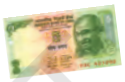

7 notes of 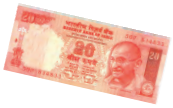

4 coins of 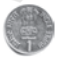

6 notes of 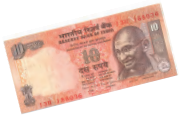

Kiran wrote the record in her diary.

11 March 2007

Money I paid — Rs 841

Money I got — Rs 600
— Rs 150
— Rs 140
— Rs 60
— Rs 40
— Rs 4

Total Rs 994

Rs 994
– Rs 841

Money I earned : Rs 153

© NCERT not to be republished

Later she paid Rs 919 to the junk collectors. When she sold the junk she got these notes and coins from Dinu.

28 coins of 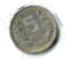

5 notes of 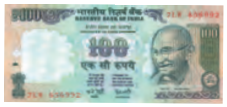

1 note of 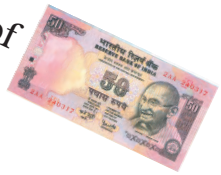

18 notes of 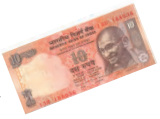

9 notes of 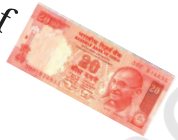

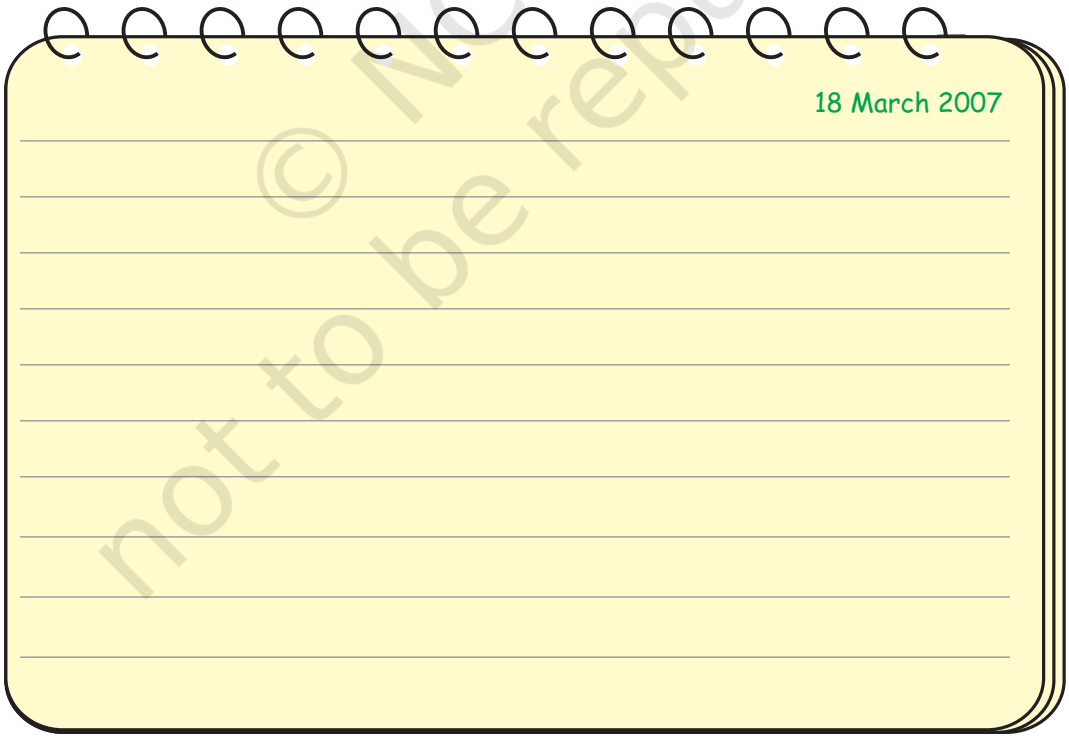

Now you make a record in her diary.

Find out how much she earned this time.

© NCERT not to be republished